Month -01

Sector : Capital Goods And Manufacturing
Annual Pattern 1st Year NSQF Level- 5
INDUSTRIAL TRAINING INSTITUTE

1.1

TRADE : FITTER-Jr. **MONTHLY TEST : WEEK NO. 1 TO 4**

DATE : ☐☐☐☐☐☐☐☐ **SEAT NO :** ☐☐☐☐☐☐☐☐☐☐☐☐☐☐

TOTAL MARKS : 100 **TIME : 2 Hrs.** **PAPER-I** **TRADE CODE : 453**

Note : Attempt all the questions. All questions carry equal marks

1. Which comes under the general safety?

A) Wear one piece overall
B) Keep the machine clean
C) Keep the floor and gangways clean
D) Stop the machine before changing the speed

2. Which machining process is used to clean the mush room head chisel?

A) By milling B) By planing
C) By shaping D) By grinding

3. Which comes under personal safety?

A) Don't wear ring, watch or chain
B) Keep the floor and gangways clean and clear
C) Take measurement only after stopping the machine
D) Disengage the automatic feeds before switching off

4. Which one of the personal protective equipment (PPE) is used for head protection?

A) Gum boots B) Helmet
C) Nose mask D) Head shield

5. What is the immediate life saving procedure

A) First aid B) Treatment
C) Intensive care D) Medical treatment

6. What Stands for CPR in the first aid?

A) Care, Prevent, Rescue
B) Cardio, Pulse, Reassurance
C) Circulation, Promote, Recovery
D) Cardio, Pulmonary, Resuscitation

7. What is the benefit of 5S?

A) Increase in wage
B) Decrease in productivity
C) Increase in productivity
D) Increase in maintenance cost

8. Which part of the chisel is to be provided a slight convexity while grinding?

A) Body B) Head
C) Shank D) Cutting edge

9. What is the method to avoid accident ?

A) By wearing safety equipment
B) Doing things in one's own way
C) Doing things with a highly skilled working practice
D) By observing safety precautions related to a job, machine and working place.

10. Which personal protective equipment is used for nose protection?

A) Ear muff B) Goggles
C) Face shield D) Nose mask

11. What is the period of golden hours in treating the serious condition person?

A) First 2 hours B) First 1 hour
C) First 30 minutes D) First 45 minutes

12. What procedure is followed to stop bleeding of a person injured ?

A) Tie bandage
B) Apply oilment
C) Apply lime over the wound
D) Apply pressure over the wound

13.

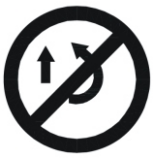

What is the indication of the sign?

A) Unguarded
B) Pedestrian crossing
C) Petrol pump
D) Overtaking prohibited

14. What are the benefits of safe working habits?

A) Loss of profits
B) Personal injury
C) Loss of production
D) Save men, money and material

15. What immediate action to be taken when a person get electrical shock?

A) Report to your authority
B) Switch off the power supply
C) Call the doctor for Medical treatment
D) Call other persons for help to rescue the victim

16. What is the accuracy of steel rule in British system?

A) 1inch B) 1/64 inch
C) 1/32 inch D) ½ inch

17. What is the base unit of length as per SI unit?

A) Metre
B) Millimetre
C) Centimetre
D) Micrometer

18. Which is used to find the centre of a round bar?

A) Divider B) Inside caliper
C) Jenny caliper D) Outside caliper

19.

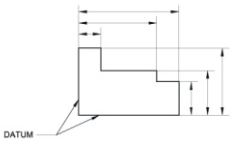

Which datum is shown in figure?

A) Line datum
B) Point datum
C) Edge datum
D) Centre line datum

20. What is the use of jenny caliper?

A) To mark Arc
C) To mark Curved line
B) To mark Angular line
D) Marking lines parallel to inside and outside

21. In which year Environment (protection) Act and rules are framed?

A) 1986 B) 1994
C) 1999 D) 2000

22.

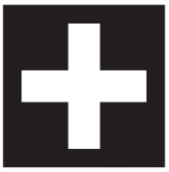

What is the indication of Information sign?

A) No smoking
B) First aid point
C) Risk of electric shock
D) Wear hand protection

23. What is the accuracy of caliper using with steel rule?

A) 1 mm B) 0.5 mm
C) 0.2 mm D) 0.1 mm

24. What is the use of divider?

A) Marking lines
B) Scribing lines
C) Scribing circles
D) Punching witness marks

25. Which material is used to make punch?

A) High speed steel B) High carbon steel
C) Low carbon steel steelmentioned D) Medium carbon

26.

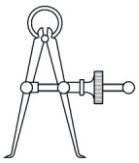

What is the name of caliper shown in figure?

A) Firm joint inside caliper
B) Spring joint inside caliper
C) Firm joint outside caliper
D) Spring joint outside caliper

27.

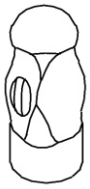

What is the name of hammer shown in figure?

A) Sledge hammer
B) Ball pein hammer
C) Cross pein hammer
D) Straight pein hammer

28. Which part of the hammer is used for forming the rivet head while riveting?

A) Face
B) Pein
C) Cheek
D) Eyehole

29. How the bench vice is specified?

A) Length of spindle
B) Width of the jaws
C) Length of fixed jaw
D) Length of movable jaw

30. Which metal is used to make flexible hacksaw blade?

A) Mild steel
B) Low alloy steel
C) Low carbon steel
D) Medium carbon steel

31. Which type of vice is used to grip the keys for cutting grooves?

A) Pipe vice B) Hand vice
C) Bench vice D) Quick releasing vice

32. What is the use of a try square?

A) To check the flatness only
B) To check the inclined component
C) To check the squareness and flatness
D) To check the parallel of the work piece

33.

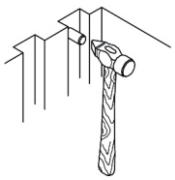

What type of Operation is carried out in the given figure?

A) Riveting
B) Parting the metal
C) Spreading the metal in one direction
D) Stirking on the metal in corner

34.

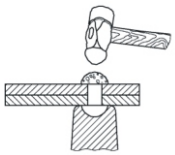

What is the name of operation shown in figure?

A) Bending
B) Riveting
C) Parting metal
D) Spreading the metal in one direction

35. What is the use of 'U' clamp provided in 'v' block?

A) For holding angular job
B) For holding irregular job
C) For holding cylindrical job
D) For holding rectangular job

36. What is the advantage of using vice clamps?

A) Job finishing
B) Better gripping
C) Easy clamping
D) Protect the work surface from damage

37. Which vice is used for holding circular shape metals?

A) Pipe vice
B) Hand vice
C) Bench vice
D) Quick releasing vice

38. Which type of vice is used for holding the work while hammering?

A) Leg vice B) Pin vice
C) Pipe vice D) Hand vice

39. How would you specify a try square?

A) Width of the blade
B) Length of the blade
C) Width of the stock
D) Thickness of the stock

40.

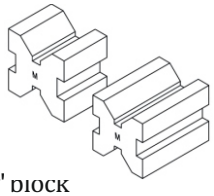

What type of 'v' block is shown in the figure?

A) Matched pair 'v' block
B) Single level single groove 'v' block
C) Single level double groove 'v' block
D) Double level single groove 'v' block

41. Which metal is used to make a file?

A) High carbon steel
B) Low carbon steel
C) Medium carbon steel
D) Chrome vanadium steel

42. Which shape of file is used for filing surfaces at right angles to the surfaces already finished?

A) Flat file B) Hand file
C) Square file D) Half round file

43. What is the value of one division in protractor?

A) 1 Degree B) 2 Degree
C) 3 Degree D) 4 Degree

44. What is the use of a cold chisel?

A) Filing B) Scraping
C) Marking D) Chipping

45.

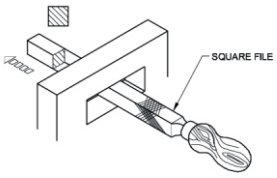

What is the use of square file is shown in figure?

A) Filing circular holes
B) Filing square openings
C) Filing rectangular openings
D Filing internal curved surfaces

46. Which cut of file is used for filing wood, leather and other soft materials?

A) Rasp cut file
B) Single cut file
C) Double cut file
D) Curved cut file

47. How would you designate the needle files?

A) BIS Number
B) Grade of cut
C) Nominal length
D) Grade of cut, nominal length and BIS

48. What is the expansion of C.G.S system?

A) Gram and second system
B) Centimetre and gram system
C) Centimetre and second system
D) Centimetre, gram and second system

49. What is the use of an ordinary depth gauge?

A) Measure thickness
B) Measure depth of slots
C) Measure internal diameter
D) Measure external diameter

50.

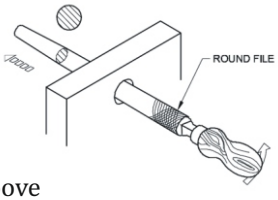

What is the use of round file shown in figure

A) Filing narrow groove
B) Enlarging circular hole
C) Filing triangular opening
D) Filing rectangular opening

SCAN ME

www.visionprakashan.com

Month -01

Sector : Capital Goods And Manufacturing
Annual Pattern 1st Year NSQF Level- 5
INDUSTRIAL TRAINING INSTITUTE

1.1

TRADE : FITTER-Jr. **MONTHLY TEST : WEEK NO. 1 TO 4**

DATE : | | | | | | | | | **PAPER-I** **TRADE CODE : 453**

TOTAL MARKS : 100

ANSWER KEY

Note : Attempt all the questions. All questions carry equal marks

Q.No.	ANS
1	C
2	D
3	A
4	B
5	A
6	D
7	C
8	D
9	D
10	D
11	C
12	D
13	D
14	D
15	B
16	B
17	A
18	C
19	C
20	D
21	A
22	B
23	B
24	C
25	B

Q.No.	ANS
26	B
27	B
28	B
29	B
30	B
31	B
32	C
33	D
34	B
35	C
36	D
37	A
38	A
39	B
40	A
41	A
42	B
43	A
44	D
45	C
46	A
47	D
48	D
49	B
50	B